Pumpkin Pie Fractions

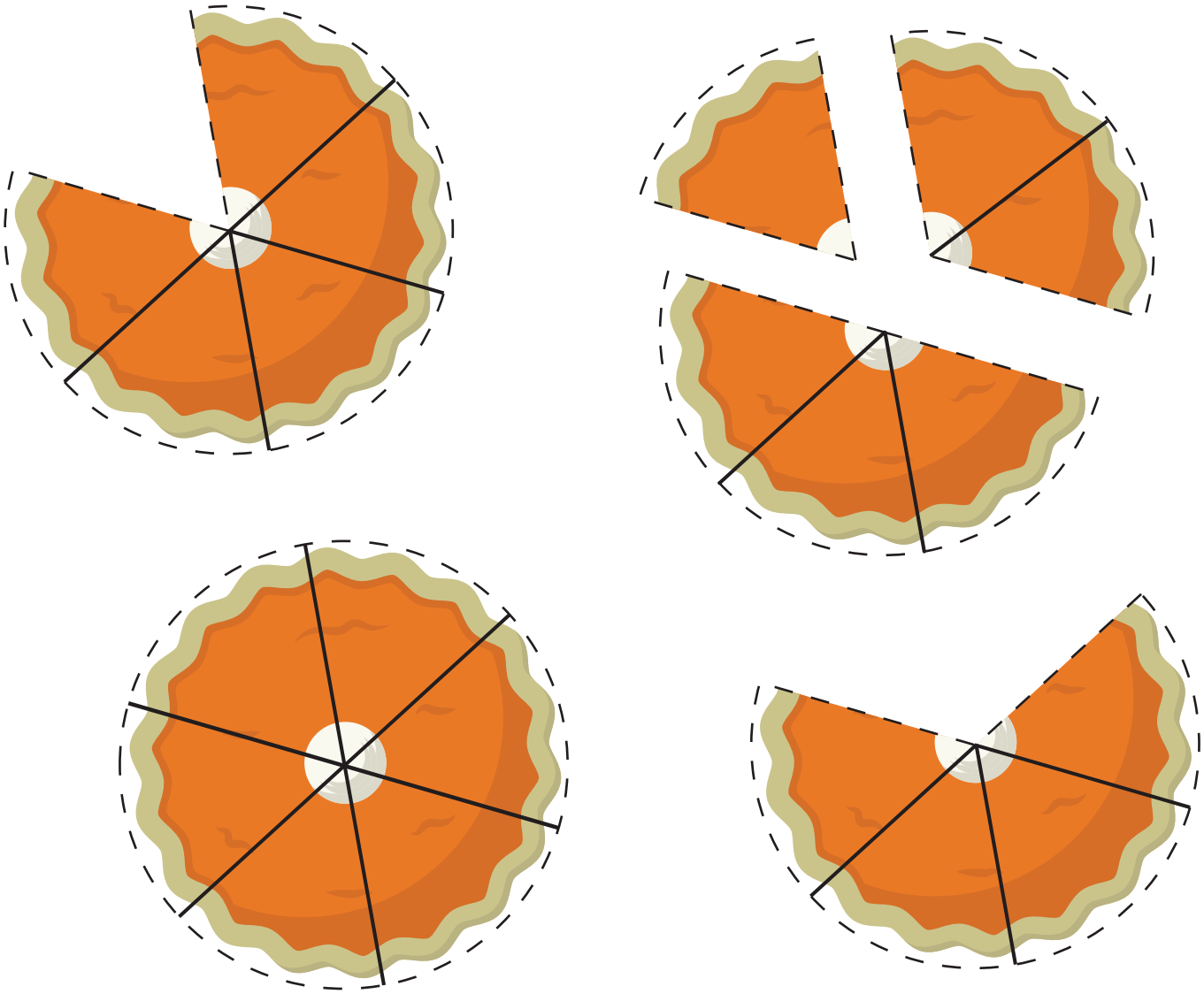

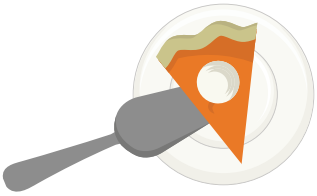

Step 1: Print and cut out the pie pictures.

Pumpkin Pie Fractions

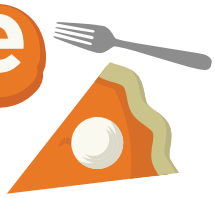

Step 2: Fill the plate with the correct number of slices.

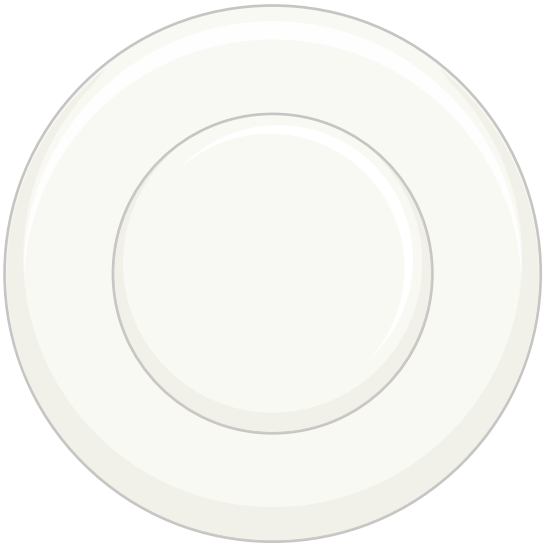

1.

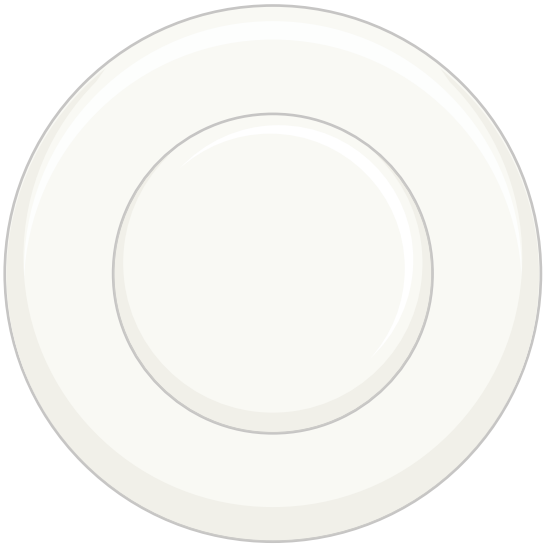

There is **1/2** of the pumpkin pie left.

2.

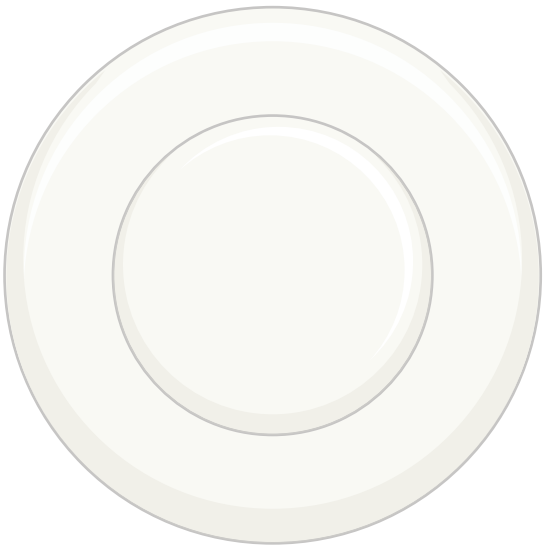

There is **2/3** of the pumpkin pie left.

3.

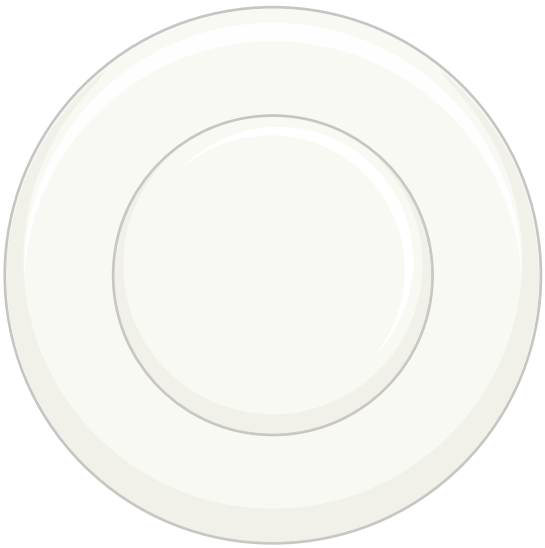

There is **1 whole** pumpkin pie left.

4.

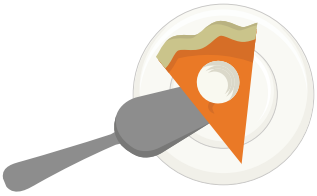

There is **1/3** of the pumpkin pie left.

Pumpkin Pie Fractions

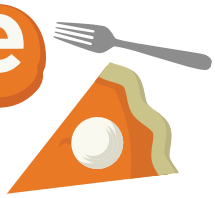

Step 2: Fill the plate with the correct number of slices.

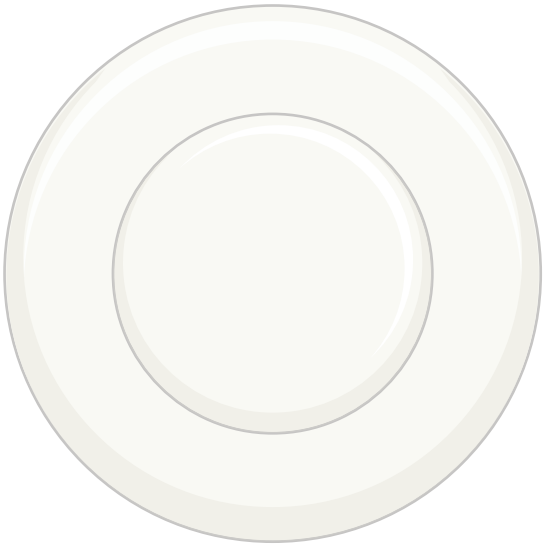

5.

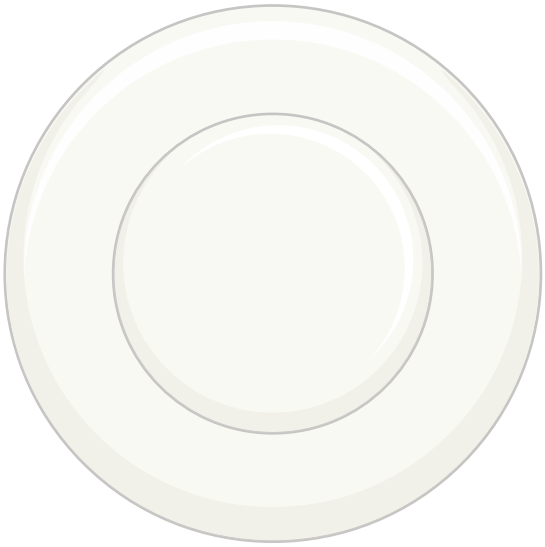

There is **1/6** of the pumpkin pie left.

6.

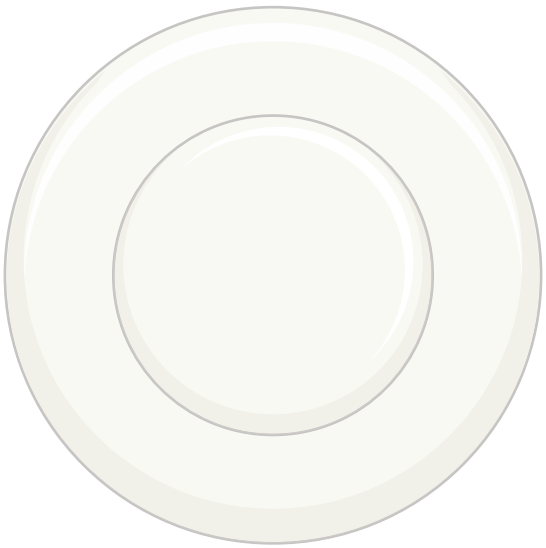

There is **5/6** of the pumpkin pie left.

7. There is no pumpkin pie left.

Pumpkin Pie Fractions

Answer key

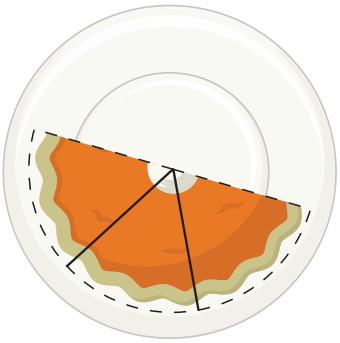

1.

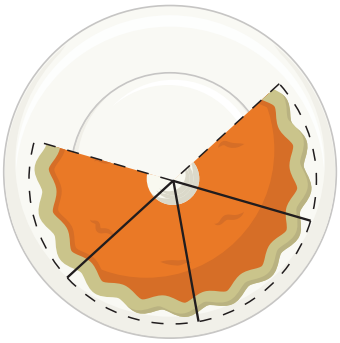

2.

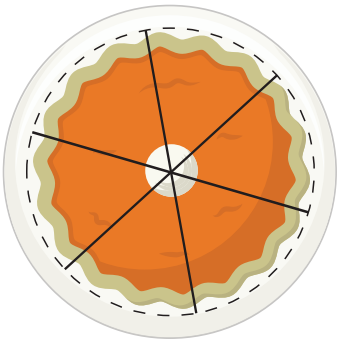

3.

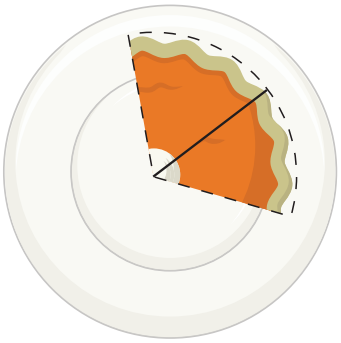

4.

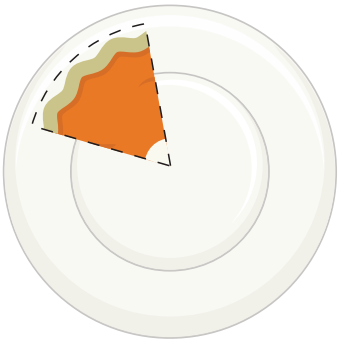

5.

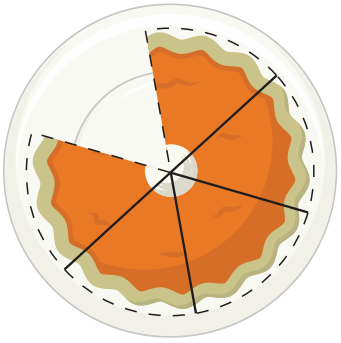

6.

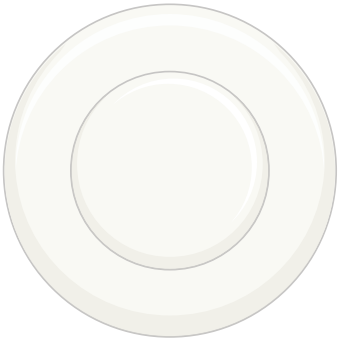

7.