PIZZA FRACTIONS

Step 1: Print and cut out the pizza pictures.

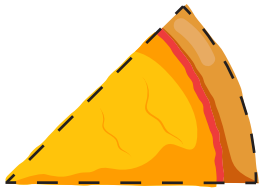

Only Cheese

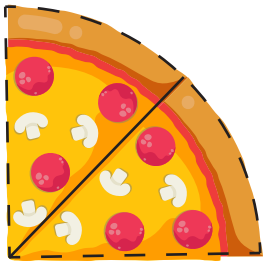

Pepperoni and Mushrooms

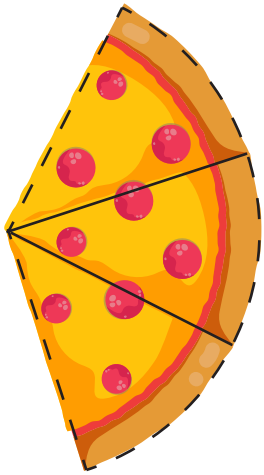

Pepperoni

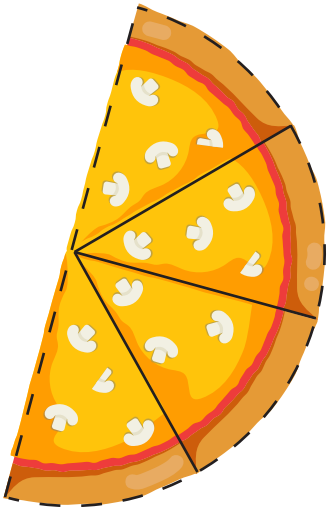

Mushrooms

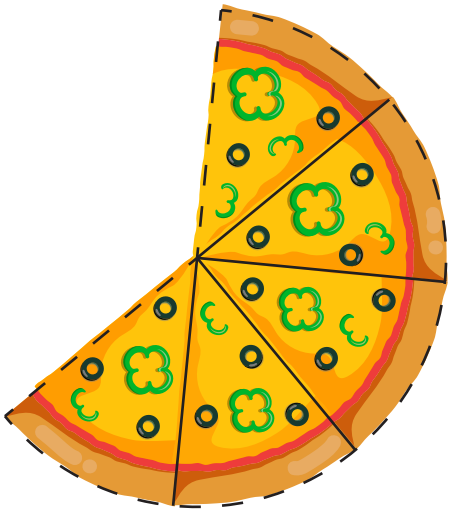

Olives and Green Peppers

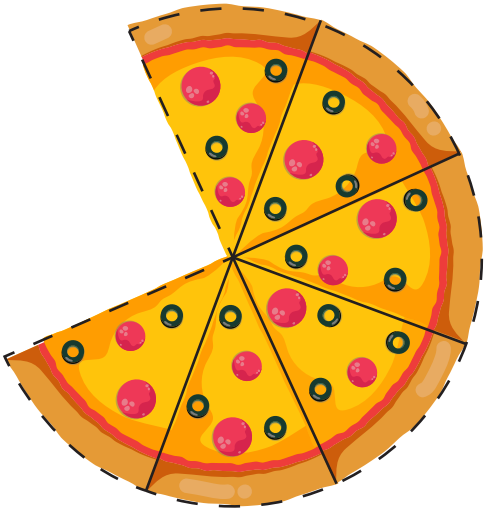

Pepperoni and Olives

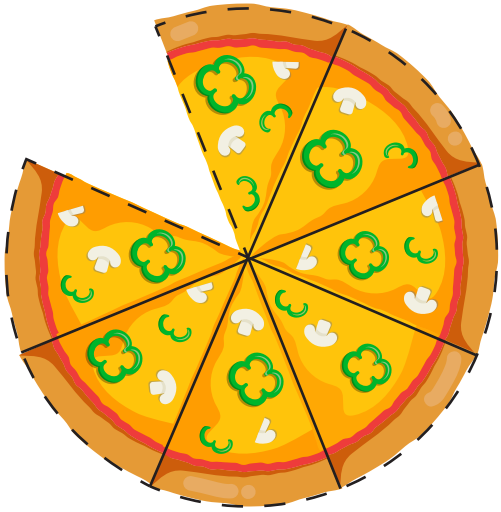

Mushrooms and Green Peppers

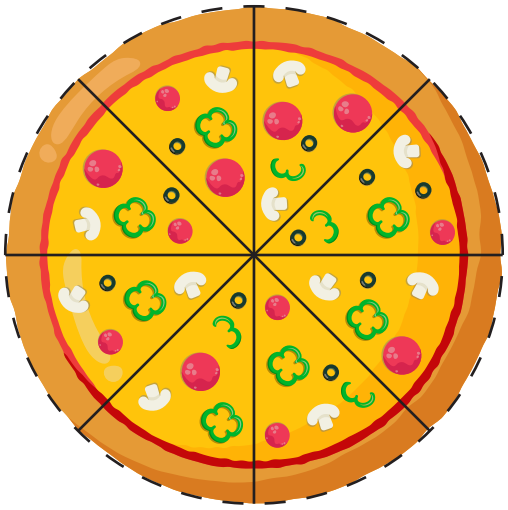

Pepperoni, Mushrooms, Olives and Green Peppers

PIZZA FRACTIONS

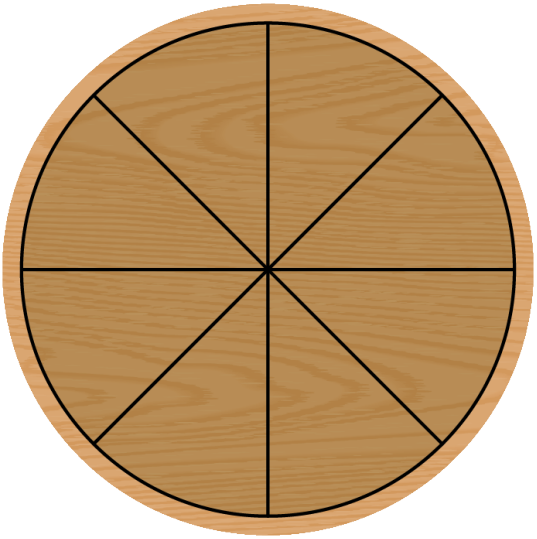

Step 2: Match the pictures to the pizza pie. Complete the fraction bar.

1.

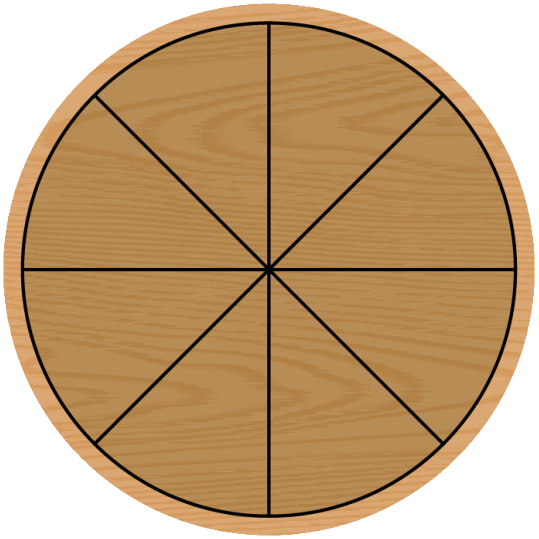

There is cheese and pepperoni on ___ of my pizza.

2.

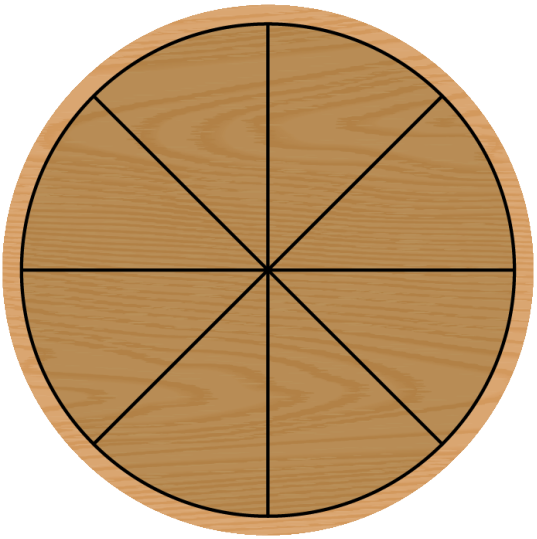

There is cheese and mushrooms on ___ of my pizza.

3.

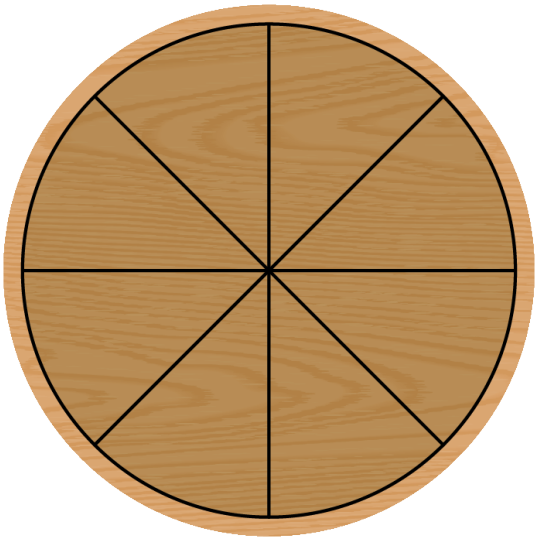

There is only cheese on ___ of my pizza.

4. There is cheese, mushrooms, and pepperoni on ___ of my pizza.

PIZZA FRACTIONS

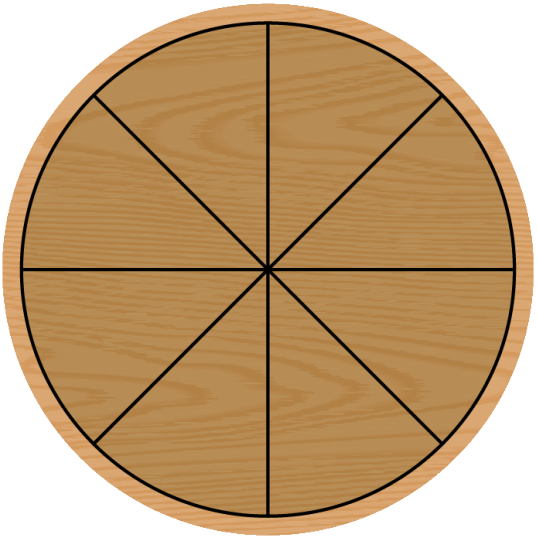

Step 2: Match the pictures to the pizza pie. Complete the fraction bar.

5.

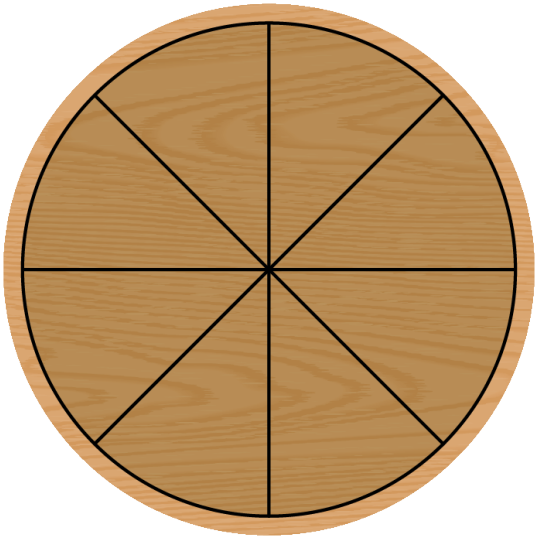

There is cheese, olives, and green peppers on ___ of my pizza.

6.

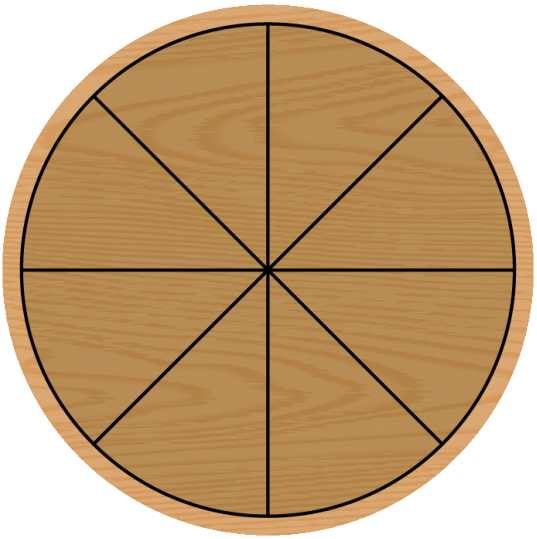

There is cheese, pepperoni, mushrooms, olives, and green peppers on ___ of my pizza.

7.

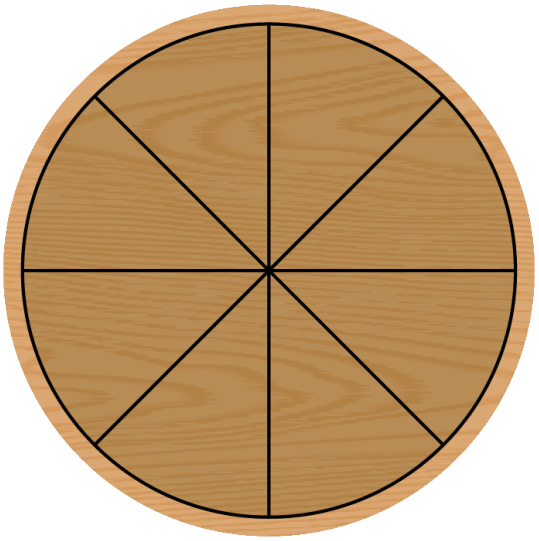

There is cheese, pepperoni, and olives on ___ of my pizza.

8. There is cheese, mushrooms, and green peppers on ___ of my pizza.